Bighelp
for education

A Catalyst For Better Education In India

Bighelp For Education

Math Bee Contest - 2018

Level-2 (grade 2)

Score Card

Name of the student : _____

Parent's Cell Phone : _____

Student Grade : _____

For the use of Math bee coordinator ONLY:

Section A&B Score : _____

Section C Score : _____

Total Score : _____

Section-A: (15 questions –Multiple Choice)

Circle the correct answers for the following questions 1 - 15:-

1)

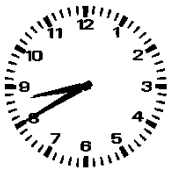

Suma went to a music concert at 7o'clock. The concert ended at the time shown in the clock below. How much time did Suma spend at the concert?

A) 1hr 40min B) 8hr 40 min C) 7hr 40min D) 40min

2) Sandy collects 100 seashells on Monday. She collects 79 seashells on Tuesday. How many more seashells does Sammy collect on Monday than on Tuesday?

A) 179 B) 105 C) 79 D) 21

3)Find the missing numbers in the pattern below?

75, 64, ____, 42, 31, 20

A)48 B)52 C)50 D)53

4) Find the value of the missing number below.

_____ x 3 = 27 + 69

A) 26 B) 27 C) 32 D) 31

5) Find the sum of 111, 222 and 333.

A)566 B) 666 C) 776 D)436

6)What is the difference between the values of the digits 1 and 9 in the number 2019?

A) 2 B)8 C)4 D)1

7)

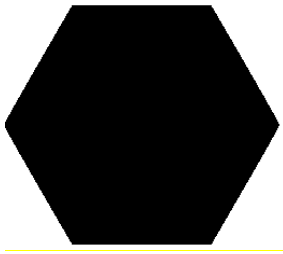

What is the name of the shape below?

A) Hexagon B) Pentagon C) Rectangle D) Heptagon

8)8 ones + 4 hundreds + 5 tens + 2 thousands = _____

A) 9452 B) 2495 C) 2458 D) 9425

9) 564 + 200 – 465 = _____

A) 299 B) 200 C) 300 D) 199

10) Srija and her 3 friends each bought 6 dolls. How many dolls did they buy altogether?

A) 12 B) 9 C) 18 D) 24

11)

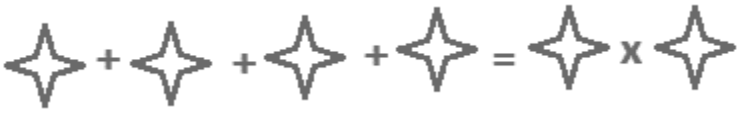

Find the value of the symbol ✧?

A) 1 B) 2 C) 3 D) 4

12)154 cents + 250 cents = $ _____

A) $404 B) $4.04 C) $4.44 D) $4.40

13) Carlos earns $50 each day. At this rate, how much money does Carlos earn at the end of each week?

A) $50 B)$300 C)$350 D)$700

14) Alex has 52 pages left to read in his book. If he reads 8 pages every night beginning on Monday. How many pages will he have left to read on Sunday?

A) 2 B) 4 C) 3 D) 12

15) Raj went to the grocery store to buy some fruits. He saw that there was a crate containing 12 red apples in it. He bought 7 apples from the crate. What fraction of the apples did he buy?

A) 5/12 B) 12/7 C)7/12 D)19

Section -B: (10 Questions - Fill in the blanks)

Fill in the blank with the correct answerfor questions 16- 25

16) Sonal's bedroom has 2 beds with four legs each, two stools with three legs each and a chair with four legs. How many legs are there in all?

Answer: _____ legs.

17) Nitya gives her five children $60 to split evenly between themselves. How much money does each child get?

Answer: $ _____

18) Sophia added 12tens to 6 hundreds. She then subtracted the result from 80 tens. What was the answer she got?

Answer: _____

19) Abhi buys three books. The prices of the three books are $5.75, $6.00 and $8.05. How much did Abhi spend altogether?

Answer: $ _____

20) Ananya wants to pick up her Aunt from the airport. If her Aunt's plane left at 8:50AM and the flight lasted for 100 min. What time will Ananya's aunt arrive?

Answer: _____ AM.

21)

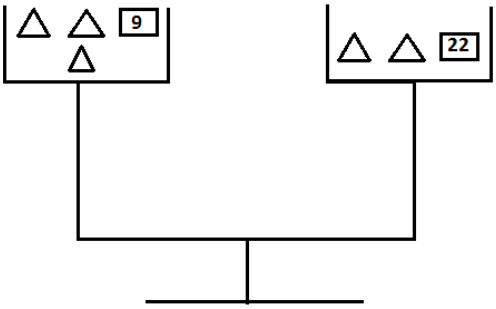

All tringles have same weight. Find the weight of a triangle?

Answer: _____

22) Tom used to have 263 stamps in his collection.His friends Pam and Ethan gave him 50 stamps each. How many stamps does Tom have now?

Answer: _____ stamps

23) The digit in the tens place of a 4-digit number is twice the digit in the thousands place. The rest of the digits are zero. If the sum of the digits is 9, what is the number?

Answer:_____

24)

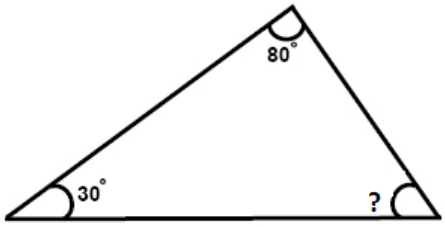

Find the missing angle of the triangle shown below?

Answer: _____ degrees

25) Two sports cars, one red and one blue, were driven 180 miles in total last week. The red car was driven 40 miles less than the blue car. How many miles was the blue car driven?

Answer: _____miles.

Section-C: (5 Questions)

Solve the problems 26-30 & write the answer in the blank provided:

26)

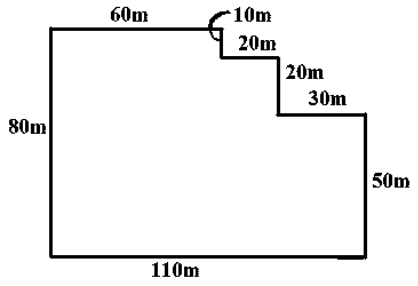

Nick wants to build a fence for his backyard, shape shown below. Find the length of the fence needed for the backyard?

Answer: _____ m

27) Jack has 2 pennies and 6 dimes. Tony has 1 quarter, 1 nickel and 1 dime. What coins can Jack give to Tony so that they have the same amount of the money?

Answer: _____

28)

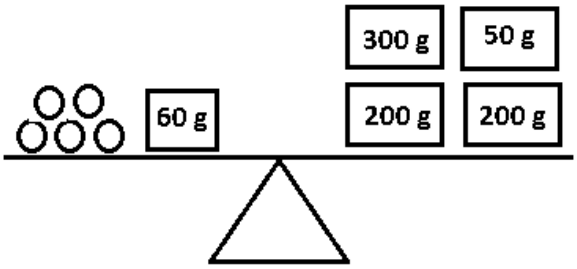

What is the weight of the five balls shown in the diagram below?

Answer: _____ g

29) Kate got up at 7:00 AM. One hour later she left for school, andshe stayed there for 7 hours. Then she got picked up by her dad. It took them 1 hour to reach home. At what time did they reach home?

Answer: _____ PM.

30) Rani ate 2/5 of a pizza. Mike ate 1/3of the same pizza. What fraction of the pizza is left?

Answer: _____pizza.

Level 2 Answer keys:

Number	Level 2	
1	A	
2	D	
3	D	
4	C	
5	B	
6	D	
7	A	
8	C	
9	A	
10	D	
11	D	
12	B	
13	C	
14	B	
15	C	
16	18	
17	$12	
18	80	
19	$19.80	
20	10:30 AM	
21	13	
22	363	
23	3060	
24	70 degrees	
25	110 miles	
26	380 m	2 marks
27	1 dime and 1 penny	2 marks. name of coins has to be there for full credit.
28	690g	Weight of five balls is 690g. If naswer given is $138 then give partial credit of 1 mark.
29	4:00 PM	
30	4/15 pizza	If they had 11/15 for pizza eaten pls give one mark. 1-11/15 is the answer